42 YEARS OF EXCELLENCE

NARAYANA EDUCATIONAL INSTITUTIONS

NARAYANA'S SENSATIONAL SUCCESS ACROSS INDIA

7 Students Secured 100 Percentile in All India JEE Main-2020

BELOW 10 — 21 RANKS (All Cat)

BELOW 100 — 113 RANKS (All Cat)

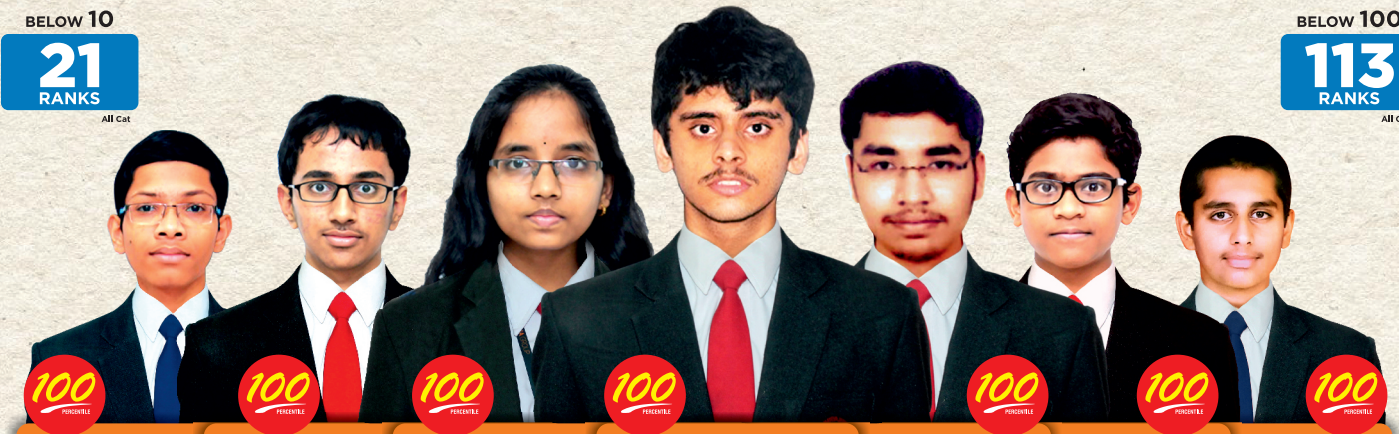

M LIKHITH REDDY	SHIVA KRISHNA	TANUJA	SWAYAM CHUBE	HARSHVARDAHAN AGARWAL	YESHASH CHANDRA	PARTH DWIVEDI
100 PERCENTILE	100 PERCENTILE	100 PERCENTILE	100 PERCENTILE	100 PERCENTILE	100 PERCENTILE	100 PERCENTILE
HT No. TL0305724	HT No. TL01330751	HT No. TL01327005	HT No. MR16303069	HT No. HR09300789	HT No. TL02305081	Appl. No. 200310166791

ADMISSIONS OPEN (2020-21)

OUR REGULAR CLASSROOM PROGRAMME

One Year Classroom Program
JEE/NEET-2021
(for students moving from XI to XII)

Two Year Classroom Program
JEE/NEET-2022
(for students moving from X to XI)

Three Year Integrated Classroom Program
JEE/NEET-2023
(for students moving from IX to X)

Four Year Integrated Classroom Program
JEE/NEET-2024
(for students moving from VIII to IX)

FOUNDATION PROGRAMMES
For NTSE, NSEJS, JSTSE, Olympiads & School/Board Exams
(for students moving to Class VI, VII, VIII, IX & X)

APEX BATCH
Two years school Integrated Classroom Program - 2022
For JEE Main & Advance / NEET (for XI Studying Students)
Course Feature: • Complete Coverage of CBSE • Regular Classes • Weekly Test & Regular Analysis • Lab Facility • Motivation & Counseling • Competetive Exam Prep. • Ample time for self stuty

Online Classes for IIT/NEET/Foundation/Olympiads

- Access Recording of Past Classes on n-Learn App
- Online Parent Teacher Meeting
- Personalized Extra Classes & Live Doubt Solving
- Hybrid/Customized Classroom model
- Video Solution of Weekly/Fortnightly Test
- Printed Study Material will be sent by us
- n-Lean App
- Counselling Motivational sessions
- Affordable Fee
- Doubt Classes / Practice Classes
- Provision to Convert from online to regular classroom programme
- Once Classes resume by just paying nominal fee

Online Test

- Micro & Macro Analysis
- Relative performance (All India Ranking)
- Question wise Analysis
- Unlimited Practice Test
- Grand Test

NARAYANA Digital Classes
STUDY ONLINE FROM HOME

For Class 7th to 12th+

TOLL FREE : 1800 102 3344 | Visit us at : www.narayanagroup.com

NARAYANA
EDUCATIONAL INSTITUTIONS

42 YEARS OF EXCELLENCE

SRAMAYEVA JAYATHE

THE NARAYANA GROUP

JEE-MAIN-2021

FEBRUARY ATTEMPT

26.02.2021_SHIFT-II

PHYSICS

PHYSICS

1. Which of the following graph represents the relation between velocity and displacement for a body performing SHM.

(1) Ellipse (2) Circle (3) Hyperbola (4) Helix

Ans. **(1)**

Sol. $v = \omega\sqrt{A^2 - x^2}$

$$\frac{v^2}{A^2\omega^2} + \frac{x^2}{A^2} = 1$$

$\therefore$ Ellipse is the correct graph.

2. **Statement (1) :-** Time period of second's pendulum is 1 sec.

Statement (2) :- Time taken between two extreme positions in second's pendulum is 1 sec.

(1) Statement (1) is correct, statement-(2) is correct but not correct explanation.

(2) Statement (1) is correct, statement (2) is correct and it is correct explanation.

(3) Statement (1) is correct, statement (2) is wrong.

(4) Statement (1) is wrong and statement (2) is also wrong.

Ans. (1)

3. A particle is thrown in air, following trajectory $y = \alpha x - \beta x^2$, where α and β are constant, x and y are horizontal line and vertical line respectively. It's angle of projection ..... and maximum height .....?

(1) $\tan^{-1}(\alpha), \frac{4\alpha^2}{\beta}$ (2) $\tan^{-1}(\alpha), \frac{\alpha^2}{4\beta}$ (3) $\tan^{-1}(\beta), \frac{\beta^2}{4\alpha}$ (4) $\tan^{-1}(\beta), \frac{\beta}{4\alpha}$

Ans. **(2)**

Sol. For $y_{mex} \Rightarrow \frac{dy}{dx} = \alpha - 2\beta x = 0$

$$x = \frac{\alpha}{2\beta}$$

$$y_{max} = H_{max} = \alpha \times \frac{\alpha}{2\beta} - \beta\left(\frac{\alpha}{2\beta}\right)^2$$

$$= \frac{\alpha^2}{2\beta} - \frac{\alpha^2}{4\beta} = \left(\frac{\alpha^2}{4\beta}\right)$$

$$2x = R = \frac{\alpha}{\beta} = \frac{2u^2 \sin\theta\cos\theta}{g}$$

$$H = \frac{\alpha^2}{4\beta} = \frac{u^2 \sin^2\theta}{2g}$$

$\tan\theta = \alpha$

$\theta = \tan^{-1}(\alpha)$

4. Cord is wrapped around a wheel in vertical plane and it can rotate about horizontal axis. At the end of string a block of weight mg is attached. System is released from rest. Find square of angular frequency when block descends by height h.

(1) $\frac{2mgh}{I+mR^2}$ (2) $\frac{mgh}{I+2mR^2}$ (3) $\frac{2mgh}{I+2mR^2}$ (4) $\frac{mgh}{I+mR^2}$

Ans. **(1)**

Sol.

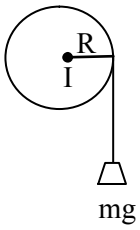

$mg - T = ma$

$TR = I\alpha$

$a = R\alpha$

$mg - \frac{I\alpha}{R} = ma$

$a = \frac{mg}{m + \frac{I}{R^2}}$

$V = \sqrt{\frac{2mgh}{m + \frac{I}{R^2}}} = \omega R$

$\omega^2 = \frac{2mgh}{I + mR^2}$

5. H-atom is free to move and it's electron is in state n = 5. Find recoil speed of atom when electron jumps from n = 5 to n = 1

(1) 4.35 m/sec (2) 1.2 m/sec (3) 13.06 m/sec (4) 0.435 m/sec

Ans. **(1)**

Sol. $E_1 = -\frac{13.6\text{ eV}}{1^2} = -13.6\text{ eV}$

$E_5 = -\frac{13.6\text{ eV}}{25} = -0.54\text{ eV}$

$E_5 - E_1 = 13.6 - 0.54 = 13.06\text{ eV}$

recoil speed $= \frac{\Delta E}{CM} = \frac{13.06\text{ eV}}{3\times10^8\times1.6\times10^{-27}}$

$= \frac{13.06\times1.6\times10^{-19}}{3\times1.6\times10^{-19}}$

$= \frac{13.06}{3} = 4.35$ m/sec

6. Find dimensional formula of λ if $\lambda = \frac{C}{V}$ (where, C = capacity ; V = Voltage)

(1) $[M^{-3}L^{-3}T^{7}A^{3}]$ (2) $[M^{-2}L^{-2}T^{7}A^{3}]$ (3) $[M^{-1}L^{-2}T^{7}A^{-3}]$ (4) $[M^{3}L^{3}T^{7}A^{-3}]$

Ans. **(1)**

Sol. $[\lambda] = \frac{[C]}{[V]} = \frac{[M^{-1}L^{-2}T^{4}A^{2}]}{[M^{2}LT^{-3}A^{-1}]}$

$= [M^{-3}L^{-3}T^{7}A^{3}]$

7. Activity of a sample is A at time t_1. If it's activity is $\frac{A}{5}$ at time t_2 then find the average life.

(1) $\frac{t_2 - t_1}{\ell n5}$ (2) $\frac{\ell n5}{t_2 - t_1}$ (3) $\frac{\ell n5}{t_2 + t_1}$ (4) $\frac{t_2 + t_1}{\ell n5}$

Ans. (1)

Sol. $A = A_0 e^{-\lambda t}$ (Radio active decay law)

$\frac{A}{5} = Ae^{-\lambda(t_2 - t_1)}$

$\ell n\ 5 = \lambda\ (t_2 - t_1)$

$\frac{1}{\lambda} = \frac{t_2 - t_1}{\ell n5}$

8.

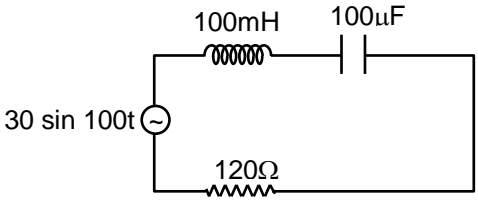

For given R-L-C circuit find out the peak current and resonance frequency.

(1) 2A, 10 Hz (2) 0.2A, 5Hz (3) 2A, 5Hz (4) 0.2A, 10 Hz

Ans. (2)

Sol. $Z = \sqrt{R^2 + (X_L - X_C)^2} = \sqrt{120^2 + (10 - 100)^2} = 150\Omega$

$I_0 = \frac{V_0}{z} = \frac{30}{150} = 0.2A$

$\omega = \frac{1}{\sqrt{LC}} = \frac{1}{\sqrt{10^{-1} \times 10^{-4}}} = \frac{1}{\sqrt{10^{-5}}} = 2\pi f$

$f = \frac{100}{2\pi\sqrt{10}} = \frac{100}{2 \times 10}$ 5Hz

9.

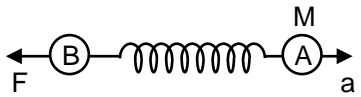

Two blocks of same mass M are connected to spring. A constant force F is applied on B. A moves away from B at some instant with accelerations a. Find the accelerations of A.

(1) $\frac{F + Ma}{M}$ (2) $\frac{F - Ma}{M}$ (3) $\frac{M}{F + Ma}$ (4) $\frac{M}{F - Ma}$

Ans. (1)

Sol. $Kx = Ma$

$F + Kx = Ma_B$

$F + Ma = Ma_B$

$a_B = \frac{F}{M} + a$

10.

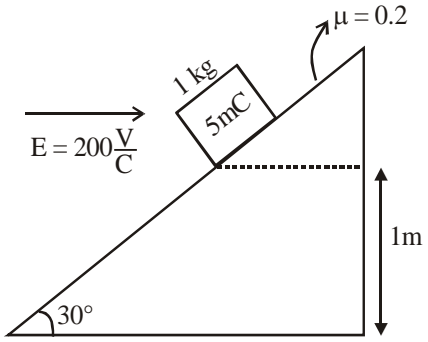

Find the time taken by block to reach bottom most point.

(1) 0.92 s (2) 1.13 s (3) 2.1 s (4) 0.7 s

Ans. **(2)**

Sol.

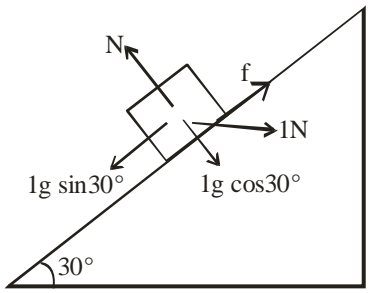

$$t = \left(\frac{1}{2} + 9.8\frac{\sqrt{3}}{2}\right) \times 0.2$$

$$t = \sqrt{\frac{2s}{a}}$$

$$a = \frac{9.8}{2} - (0.2)\left(\frac{1}{2} + 9.8\frac{\sqrt{3}}{2}\right)$$

$$= 4.9 - 1.79 \approx 3.1$$

$$= \frac{2}{\sqrt{a}} = \frac{2}{\sqrt{3.1}}$$

$$\approx 1.13 \text{ sec}$$

11. An unknown tuning fork 'A' when sounded with tuning fork B of 340 Hz gives 5 beats. When tuning fork A is filed then beat frequency become 2 beats. What will be the frequency of tuning fork 'A'.

(1) 345 Hz (2) 335 Hz (3) 338 Hz (4) 342 Hz

Ans. **(2)**

Sol. On filing freq. increases so freq. of A would be 335. initially and on filing it would be 338 Hz. So beat freq. become 2 Hz.

12. A plane is moving in horizontal plane with 180 km/hr. Its wings span is 10 m. If $B = 2.5 \times 10^{-4}$ (Wb/m^2) exists & angle of dip is 60º at a certain position. Find EMF induced between its wings span?

(1) 108 mV (2) 66 mV (3) 50 mV (4) 80 mV

Ans. **(1)**

Sol. $\varepsilon = \beta\, \ell\, v \sin 60^\circ$

$= 0.25 \times 10 \times 180 \times \frac{5}{18} \times \frac{\sqrt{3} \times 10^{-3}}{2} = 108.1$ mV

13. A metallic wire under tension T_1 has length ℓ_1 and under tension T_2 has length ℓ_2. Find the original length of wire.

(1) $\frac{T_1\ell_1 + T_2\ell_2}{T_1 - T_2}$ (2) $\frac{T_1\ell_1 - T_2\ell_2}{T_1 - T_2}$ (3) $\frac{\ell_1 + \ell_2}{2}$ (4) $\frac{T_1\ell_2 - T_2\ell_1}{T_1 - T_2}$

Ans. **(4)**

Sol. $\frac{T_1}{A} = \frac{y(\ell_1 - \ell)}{\ell}$

$\frac{T_2}{A} = \frac{y(\ell_2 - \ell)}{\ell}$

$\frac{T_1}{T_2} = \frac{\ell_1 - \ell}{\ell_2 - \ell}$

$T_1\ell_2 - T_1\ell = T_2\ell_1 - T_2\ell$

$\frac{T_1\ell_2 - T_2\ell_1}{T_1 - T_2} = \ell$

14. A resistor of length ℓ is stretched by 25 %. Find % change in its resistance?

(1) 56% (2) 50% (3) 60% (4) 40%

Ans. **(1)**

Sol. $R_i = \frac{\rho\ell}{A}$

$R_f = \frac{\rho(1.25\ell)}{(A/1.25)} = \frac{\rho\ell}{A}(1.25)^2$

$\therefore R_f = R_i\,(1.5625)$

$\therefore R_f = R_i\,(1+0.5625)$

$\therefore \frac{R_f - R_i}{R_i} = 0.5625$

$\therefore \% \frac{\Delta R}{R} = 56.25\%$

15. If internal energy of an ideal gas is given by U = 3 PV + 4 where P & V are pressure and volume respectively, identify the type of gas.

(1) Monoatomic (2) Diatomic

(3) Polyatomic (4) Monoatomic or Diatomic

Ans. (3)

Sol. U = 3 PV + 4

$\frac{f}{2}$ PV = 3 PV + 4

$f = 6 + \frac{8}{PV}$

f > 6 ∴ Polyatomic gas.

16. **Statement (1):** If a dipole is placed inside sphere then electric flux through it will be zero but electric field is not zero at at any point of surface of sphere having radius R.

Statement (2): In a metallic conducting sphere of radius R having charge Q at distance r < R electric field is zero but electric flux through sphere of radius r is not zero.

(1) Statement (1) is correct, statement (2) is correct but not correct explanation.

(2) Statement (1) is correct, statement (2) is correct and it is correct explanation.

(3) Statement (1) is correct, statement (2) is wrong.

(4) Statement (1) is wrong and statement (2) is also wrong.

Ans. (3)

17. **Assertion:** Angular magnification of object and image is same in case of simple microscope.

Reason: We can place the object much closer to eye much less than 25 cm to get an enlarged image.

(1) Assertion and Reason both are correct Reason explains Assertion.

(2) Assertion and Reason both are correct but Reason is not correct explanation of Assertion.

(3) Assertion is correct, Reason is incorrect.

(4) Assertion is incorrect, Reason is correct.

Ans. (3)

Sol.

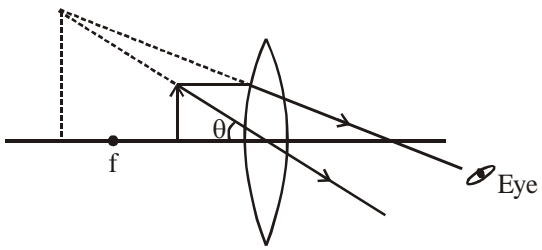

Both obtain same angle, since image can be at a distance greater than 25 cm, object can be moved closer to eye

18.

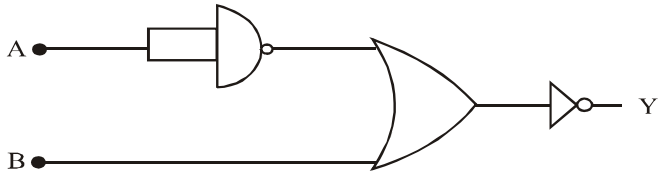

If input A is

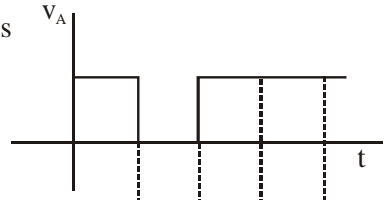

If input B is

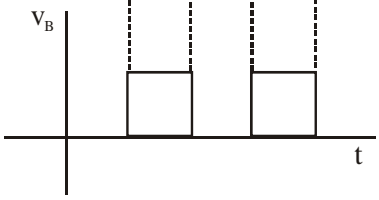

Find out put.

(1)

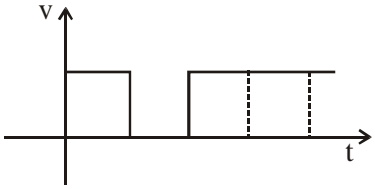

(2)

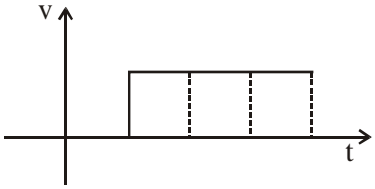

(3)

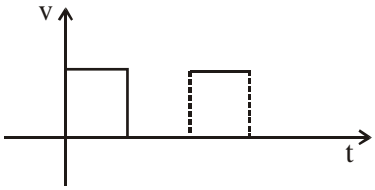

(4)

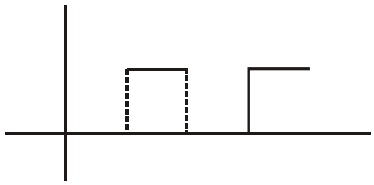

Ans. (3)

Sol. $y = \overline{\overline{A} + B} = A.\overline{B}$

19.

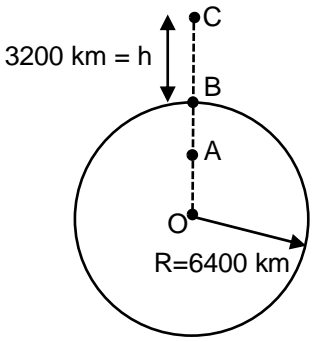

Gravitational field intensity at A and C are equal but less than point B [B lies on the surface of earth] If OA : AB = x : y , then what will be value of x. [x and y are in lowest form]

Ans. 4

Sol. $\frac{GM}{\left(\frac{3R}{2}\right)^2} = \frac{GMr}{R^3}$

OA = $\frac{4R}{9} = r$

AB = $R - \frac{4R}{9} = \frac{5R}{9}$

OA : AB

$\frac{4R}{9} : \frac{5R}{9} \Rightarrow 4 : 5 = x : y$

(x = 4)

20. Time period of simple pendulum is T. in order to cover $\frac{5}{8}$ oscillation, it takes $\left(\frac{\alpha}{\beta}\right)^T$. Find α [it starts from mean position]

Ans. **7**

Sol. Oscillation is $\left(\frac{1}{2} + \frac{1}{8}\right)$

For half oscilation, time required will be $\frac{T}{2}$

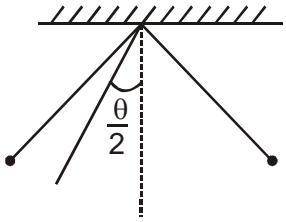

$\theta = \theta_0 \sin\omega t$

$\frac{1}{2}$ $\sin\omega t$

$\omega t = \frac{\pi}{6}$

$\therefore t = \frac{T}{12}$

$\therefore \frac{T}{2} + \frac{T}{12} = \frac{7T}{12}$

21. A body is performing SHM of amplitude a and time period T. If the position where its speed becomes half of maximum is $\frac{\sqrt{x}A}{2}$, then find the value of x.

Ans. **3**

Sol. $v = \omega\sqrt{A^2 - x^2}$

$$\frac{A\omega}{2} = \omega\sqrt{A^2 - x^2}$$

solving we get

$$x = \frac{\sqrt{3}A}{2}$$

22.

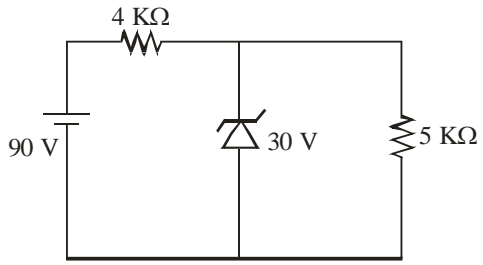

A Zener diode circuit is given in figure. Find out current through Zener diode in mA.

Ans. **9**

Sol.

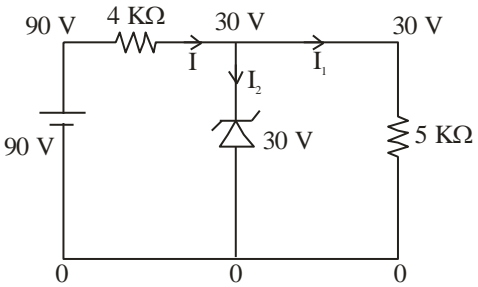

$$I = \frac{90 - 30}{4} = 15\text{mA}$$

$$I_1 = \frac{30}{5K\Omega} = 6\text{mA}$$

I_2 = 15mA – 6mA = 9mA

Ans. = 9

23. If 27 small drops, each of 10 volt are combined to form a big drop. What will be the potential of bigger drop in volt.

Ans. **90**

Sol. $v = \frac{kq}{r} = 10v$

$$27 \times \frac{4}{3}\pi r^3 = \frac{4}{3}\pi R^3$$

R = 3r

$$v' = \frac{k \times 27q}{3r} = 90 \text{ volt}$$

24. An ideal gas follows a polytrophic process $V = K\,T^{2/3}$ [K is a constant]. If Temp of gas is raised by 90°C, work done by gas is xR. Find x?

Ans. 60

Sol. $V = KT^{2/3}$

$V^{3/2} = (K)^{3/2}\,T$

$\therefore\ TV^{-3/2} = \text{const.} \Rightarrow x-1 = -3/2$

$\therefore\ x = -1/2$

$\therefore\ \omega = \dfrac{nR\Delta T}{-x+1}$

$= \dfrac{1(R)(90)}{+\frac{1}{2}+1} = 60R$

25. Two beams of different intensity, such that photon energy in 1st is twice the work function and in other one is ten times the work function are incident on metal plate. If the ratio of maximum speed of photoelectron in the two cases is x : y, find x.

Ans. 1

Sol. Case–1.

$2\phi - \phi = \dfrac{1}{2}mv_1^2$ …(i)

Case –2

$10\phi - \phi = \dfrac{1}{2}mv_2^2$ ….(ii)

Dividing (i) and (ii)

$\dfrac{\phi}{9\phi} = \dfrac{v_1^2}{v_2^2}$

$\dfrac{1}{3} = \dfrac{v_1}{v_2}$

$\therefore\ x = 1$

26. An aeroplane is flying horizontally with velocity 180 km/h. Magnetic field of earth is $B = 2.5\times10^{-4}$ T and dip angle at that place is 60º. If the span of wings is 10 m. Find EMF induced in the wings.

Ans. 108

Sol.

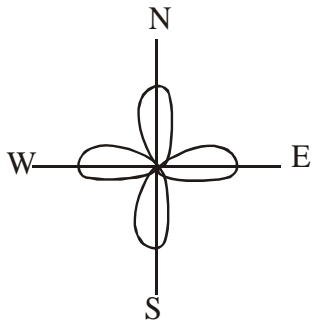

$\sum = B \perp v\ell$

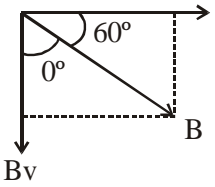

$\sin 60^o = \frac{Bv}{B}$

$\frac{\sqrt{3}}{2} = \frac{Bv}{B}$

$Bv = \frac{\sqrt{3}}{2} B$

$E = \frac{\sqrt{3}}{2} B \ell v$

$= \frac{\sqrt{3}}{2} \times 2.5 \times 10^{-4} \times 10 \times 180 \times \frac{5}{18}$

$= \frac{\sqrt{3}}{2} \times 2.5 \times 5 \times 10^{-2}$

$= 10.825 \times 10^{-2}$

$= 108$ mv

27.

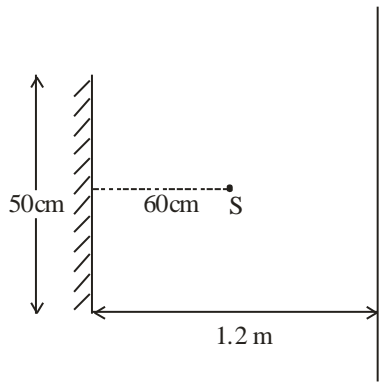

A source of light S is placed midway between mirror and line of motion of a person. Find the maximum distance m cm upto which person can see the image of object.

Ans. 150

Sol.

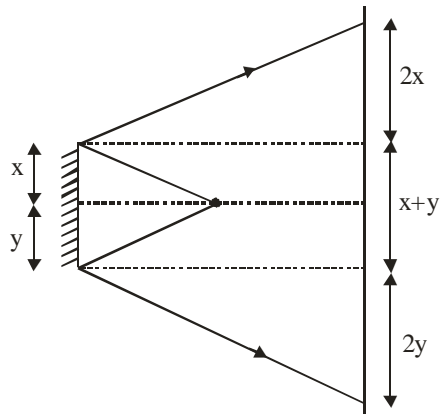

= 3 (x + y)
= 3(50)
= 150 cm

28. Coming soon.
Ans.
Sol.
29. Coming soon.
Ans.
Sol.
30. Coming soon.
Ans.
Sol.